Lotus
LKG
Semester - II

SUMMATIVE ASSESSMENT - II

Syllabus:
(Page No. : 38 - 70)

Class - LKG :: Semester - II : Mathematics

Time : $2^1/_2$ Hour | Max. Marks : 50

50

Name : Section : Roll No.

I. Write the numbers from 1 to 20. [10 M]

II.

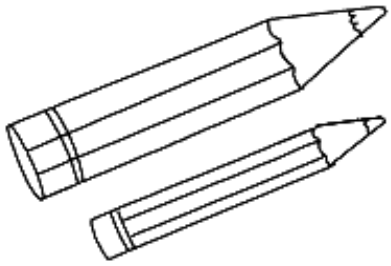

Colour the thick pencil. (2 M)

III. Match the groups with the same number of objects. [5 x 1 = 5 M]

1. 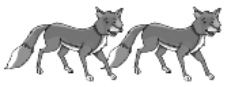 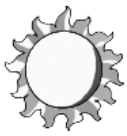

2. 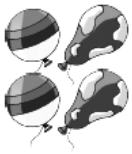 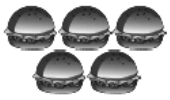

3. 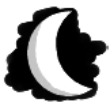 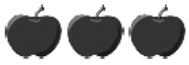

4. 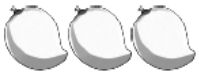 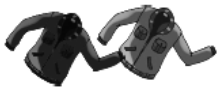

5. 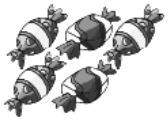 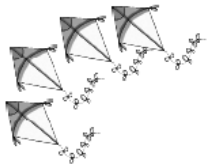

IV. Write the missing numbers. [2 x 2 = 4 M]

1. 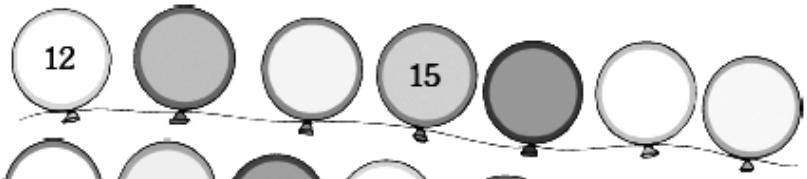

2. 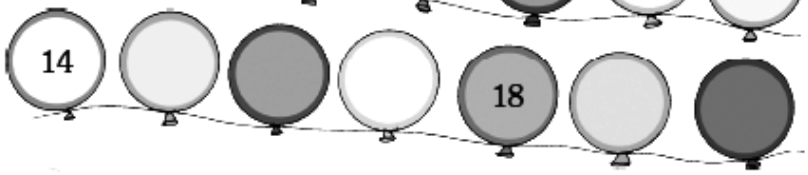

V. Count and write the number. [4 x 1 = 4 M]

1. 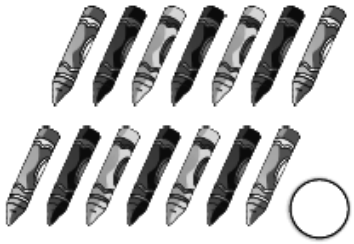

2. 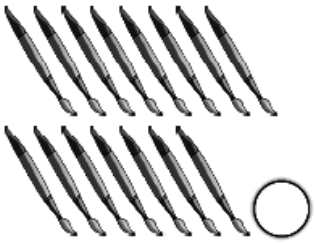

3. 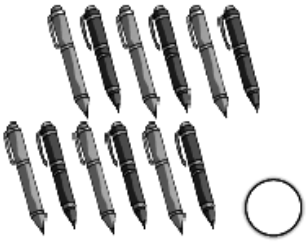

4. 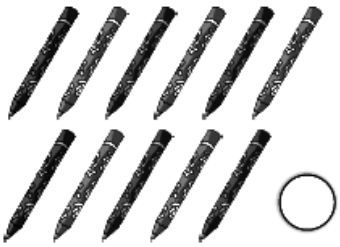

VI. Match the following. [4 M]

1. 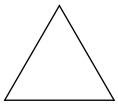 square

2. 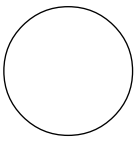 rectangle

3. 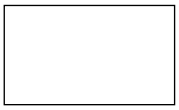 circle

4. 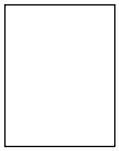 triangle

VII.

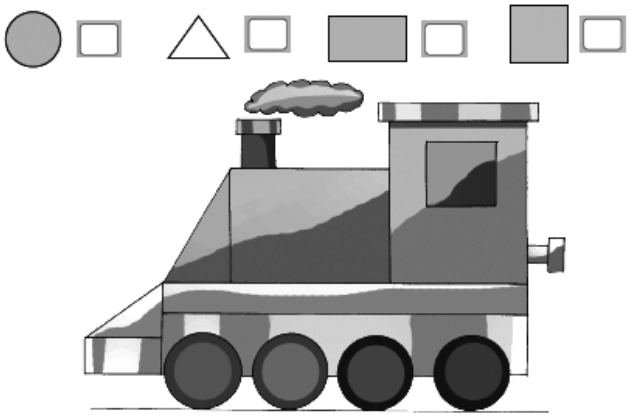

Look at the picture below. Count and write number of [5 M]

VIII. How much money the following coins show ? [6 x 1 = 6 M]

1.

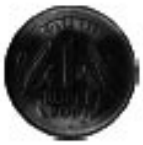

₹ .....

2.

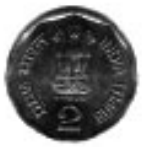

₹ .....

3.

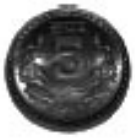

₹ .....

4.

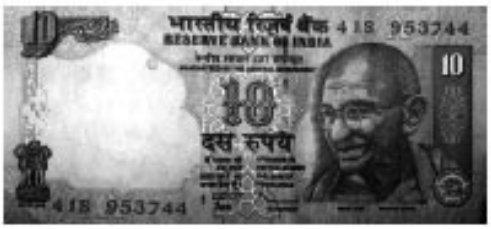

₹ .....

5.

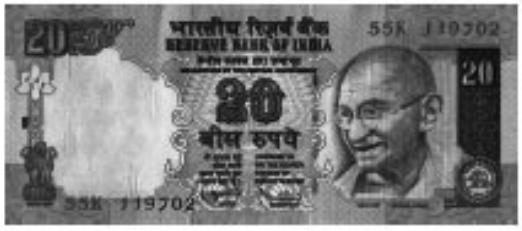

₹ .....

6.

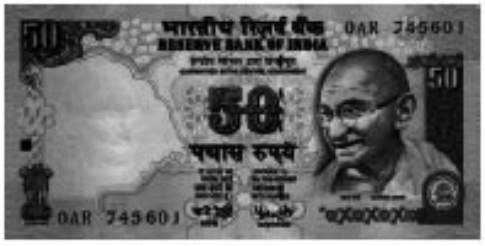

₹ .....

IX.

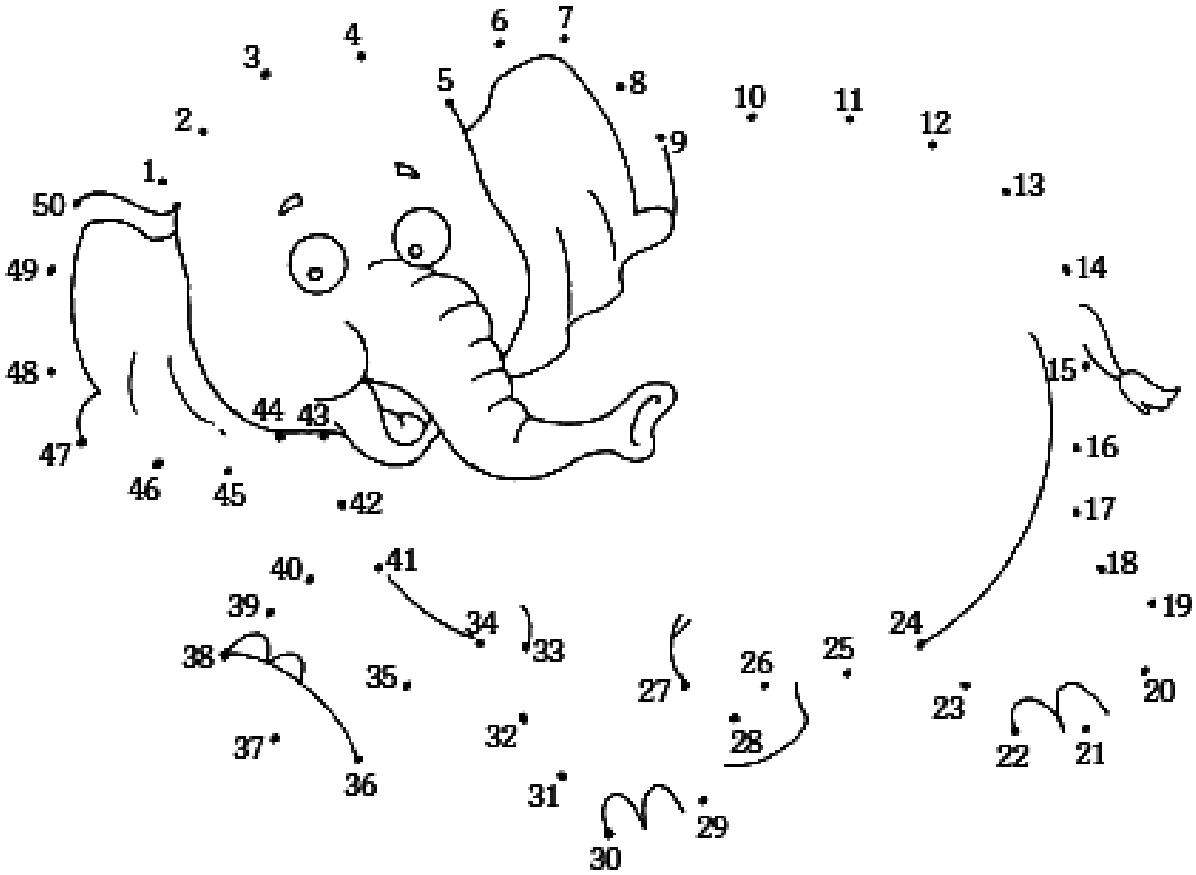

Join the numbers from 1 to 50. [10 M]

★★★★★